Count the items:

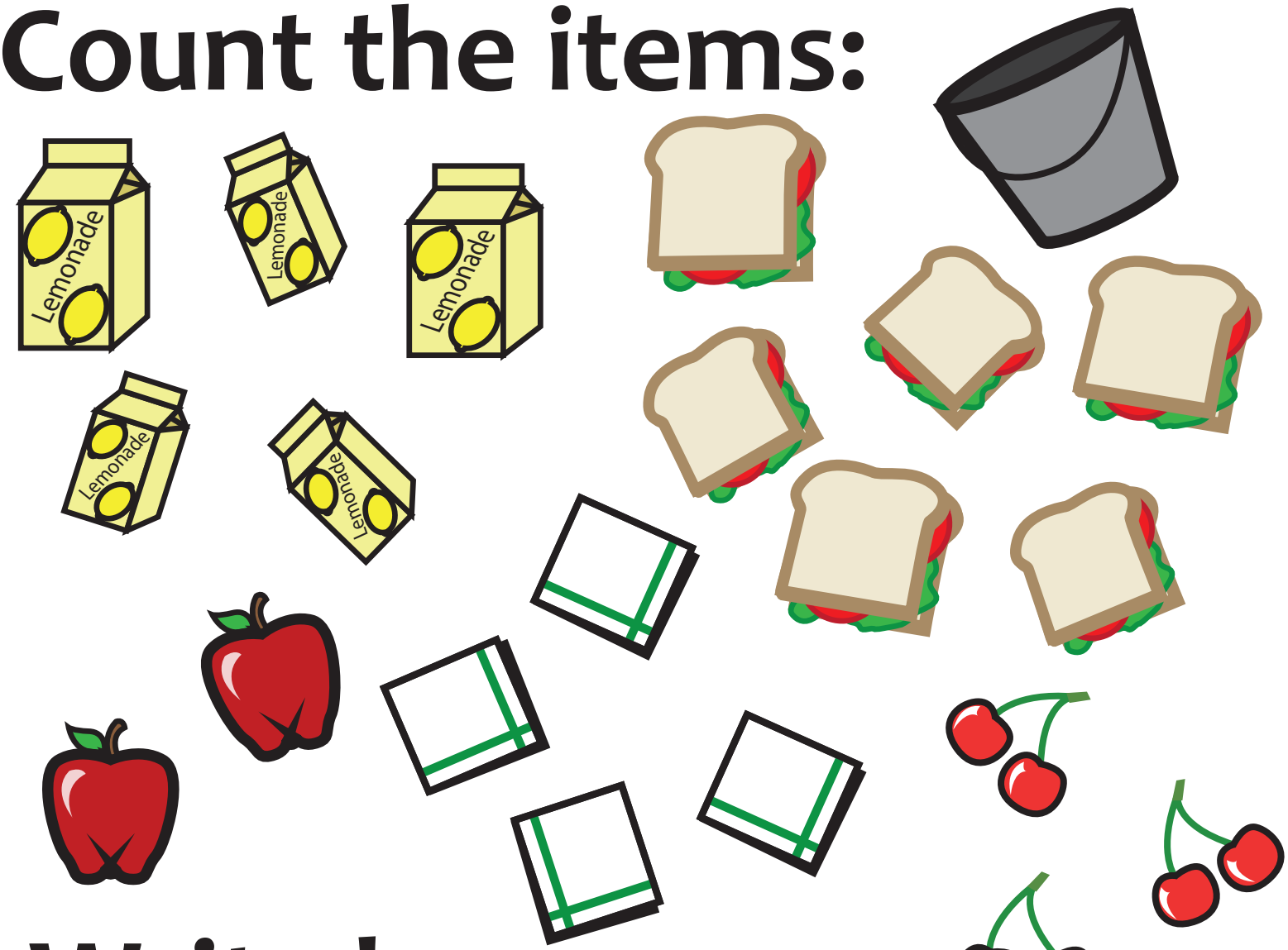

Write how many:

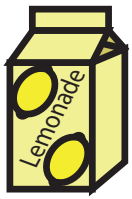	5
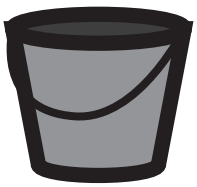	1
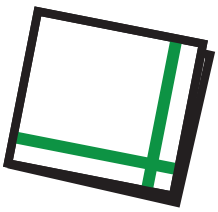	4
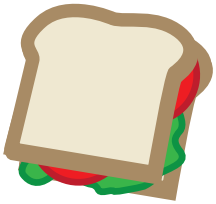	6
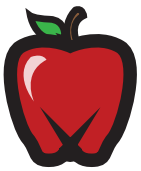	2
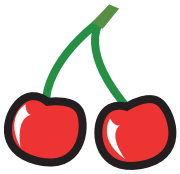	3