Count the items:

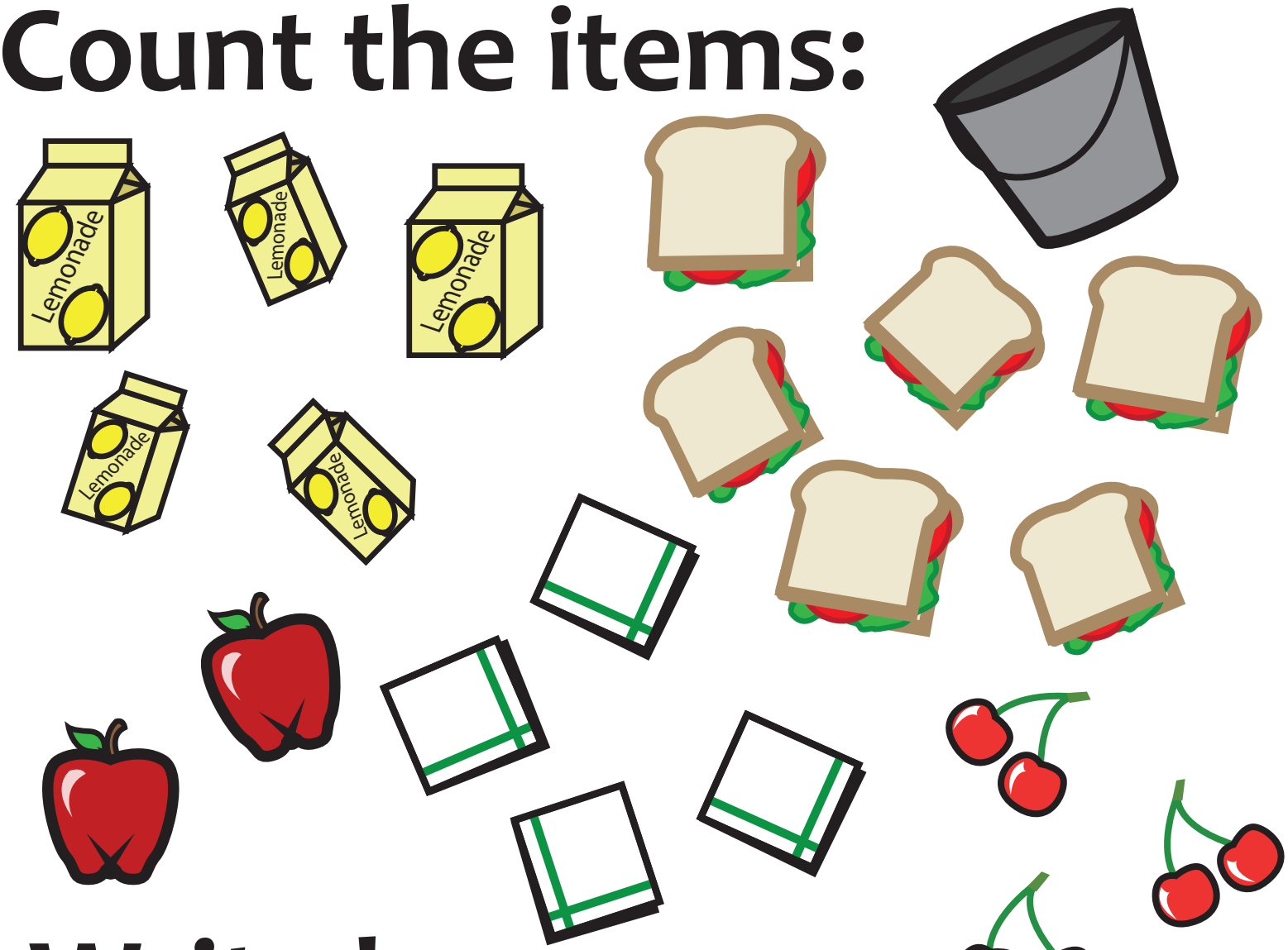

Write how many:

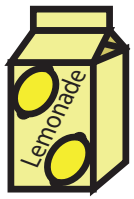	_____
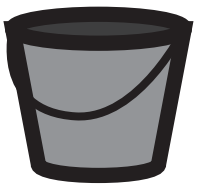	_____
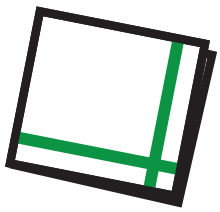	_____
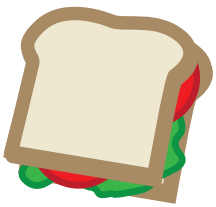	_____
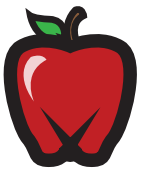	_____
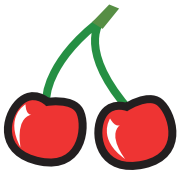	_____